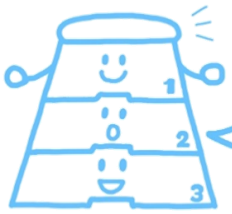

なかまづくりとかず 9

◎ あわせて７になるかず

7

日にち：　　月　　日

名まえ

・いくつでしょう。□にすうじをかきましょう。

①

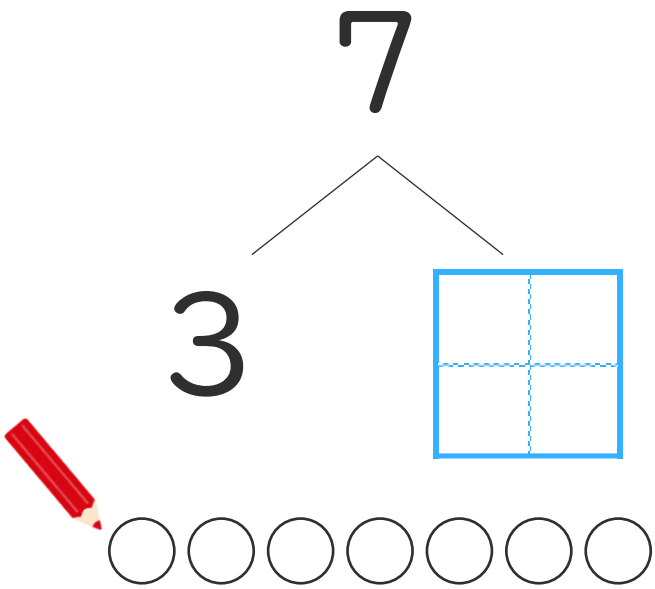

③

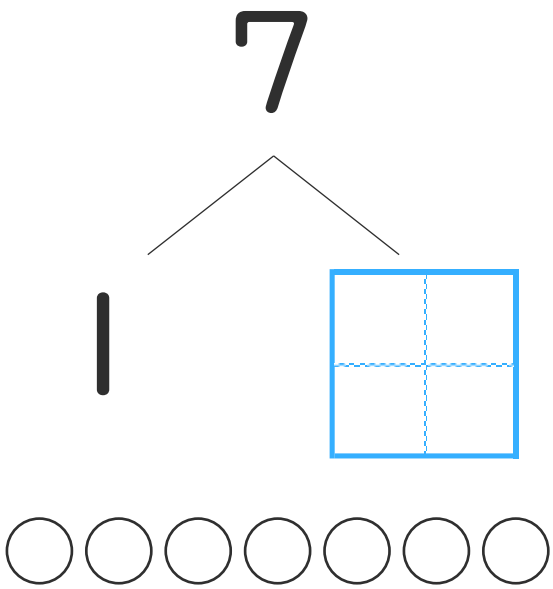

②

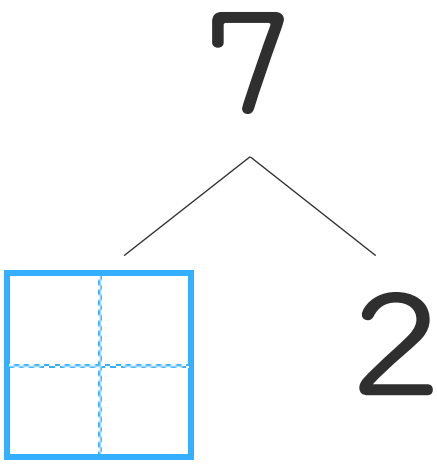

④

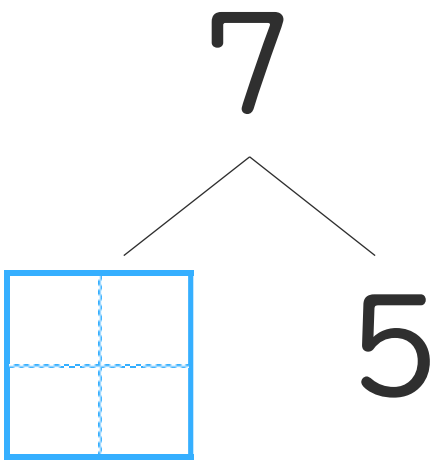

すらすらぷりんと

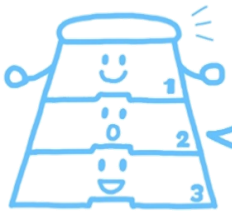

なかまづくりとかず 9

◎ あわせて７になるかず

7

日にち：　　月　　日

名まえ

・いくつでしょう。□にすうじをかきましょう。

①

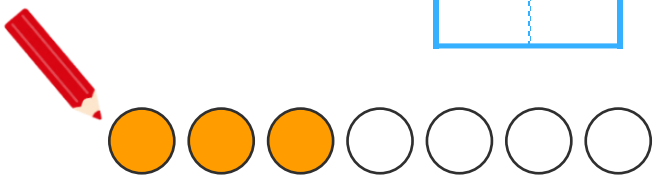

7

3　4

③

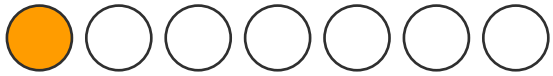

7

1　6

②

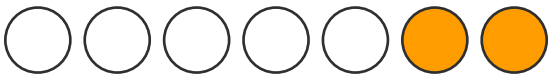

7

5　2

④

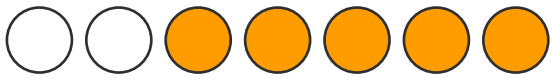

7

2　5

すらすらぷりんと