三角形と角 3

◎ コンパスを使った
二等辺三角形のかき方

11

日にち：　　月　　日

名まえ

1　次の二等辺三角形をかきましょう。

①

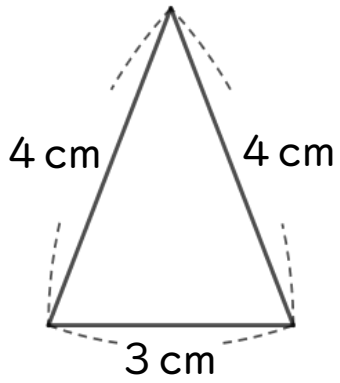

②

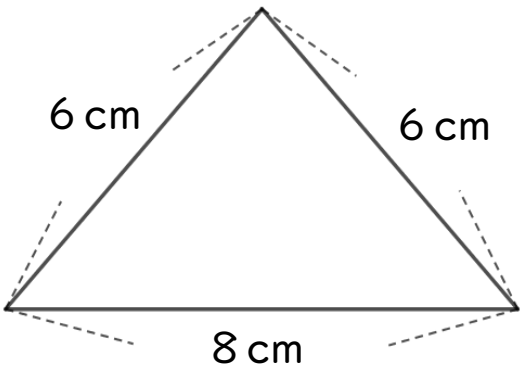

2　下の図で、正三角形と二等辺三角形をえらびましょう。

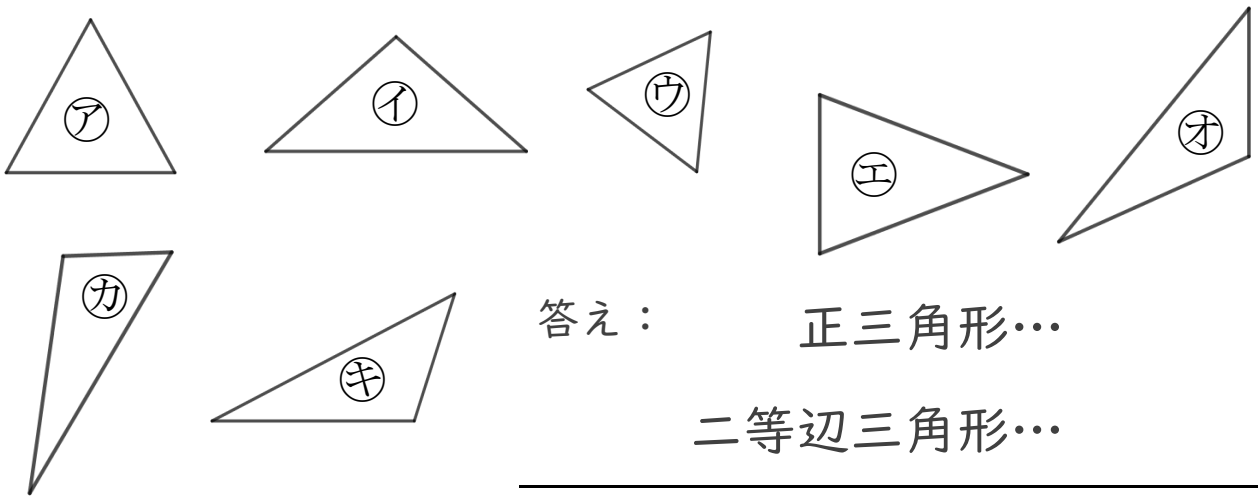

答え：　正三角形…

二等辺三角形…

すらすらぷりんと

三角形と角 3

◎ コンパスを使った
二等辺三角形のかき方

11

日にち：　　月　　日

名まえ

1　次の二等辺三角形をかきましょう。

①

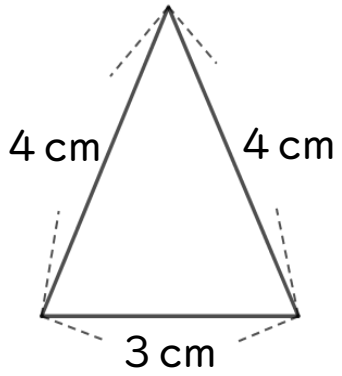

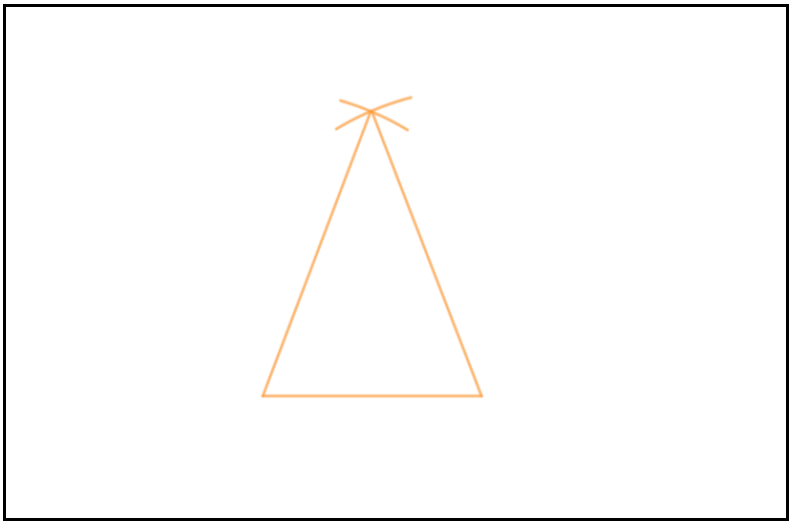

②

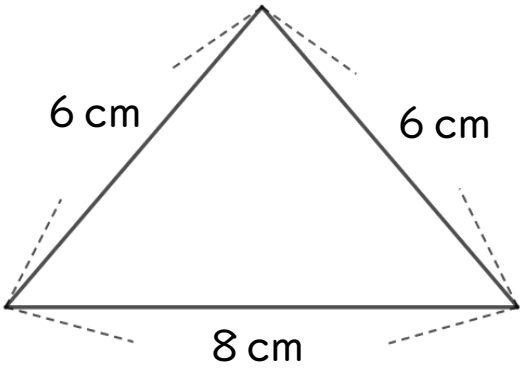

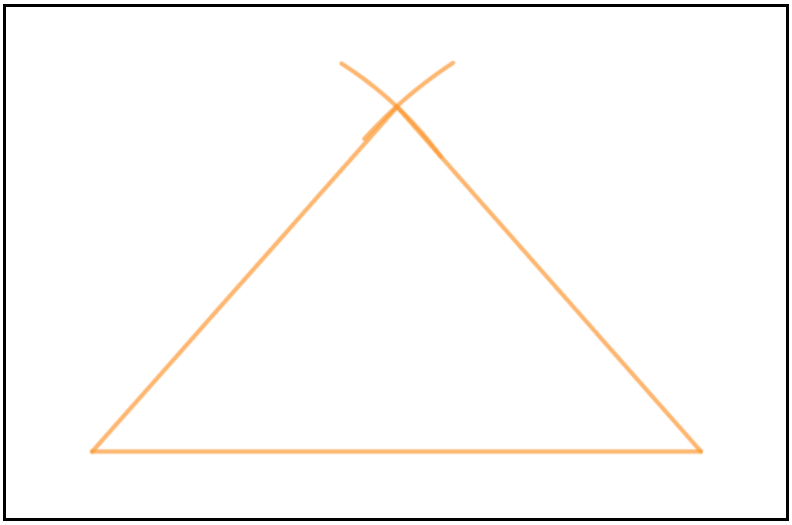

2　下の図で、正三角形と二等辺三角形をえらびましょう。

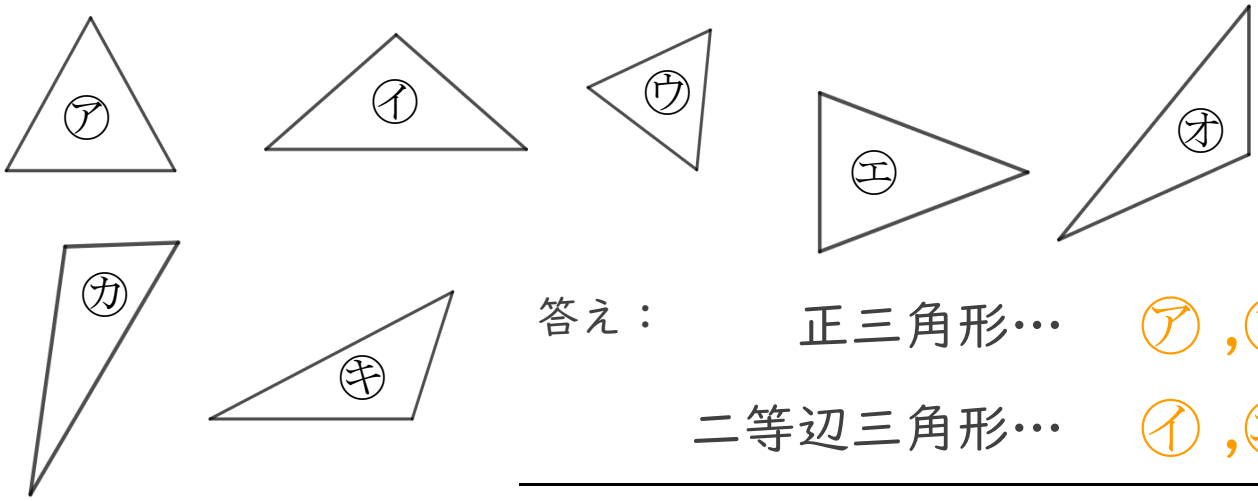

答え：　正三角形…　㋐，㋒

二等辺三角形…　㋑，㋓

すらすらぷりんと