# 拡大図と縮図 3

◎ 三角形の拡大図の作図（コンパス）

15

めざせ100点！

てん

名まえ

・次の図形の２倍の拡大図を書きましょう。(各50点)

①

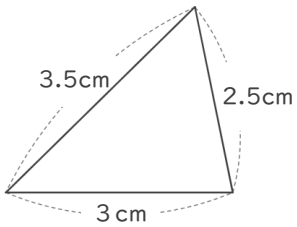


②

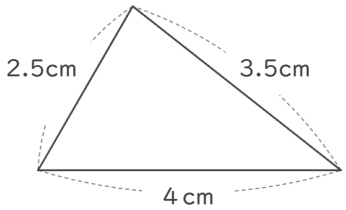




すらすらぷりんと

# 拡大図と縮図 3

◎ 三角形の拡大図の作図（コンパス）

15

めざせ100点！ てん

名まえ

・次の図形の２倍の拡大図を書きましょう。(各50点)

①

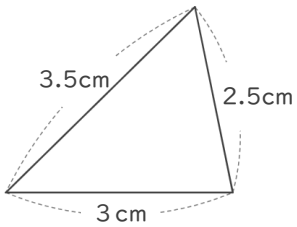

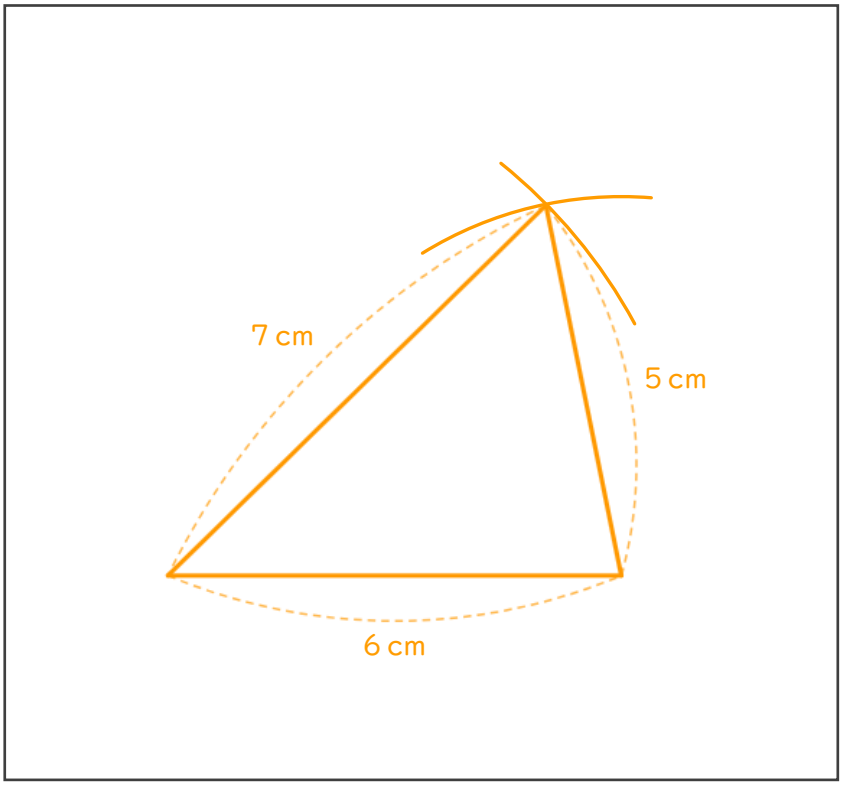

3 cm × 2 ＝ 6 cm

3.5cm × 2 ＝ 7 cm

2.5cm × 2 ＝ 5 cm

②

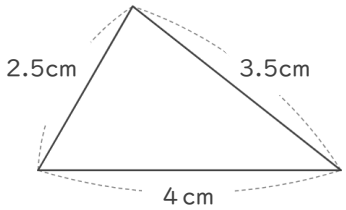

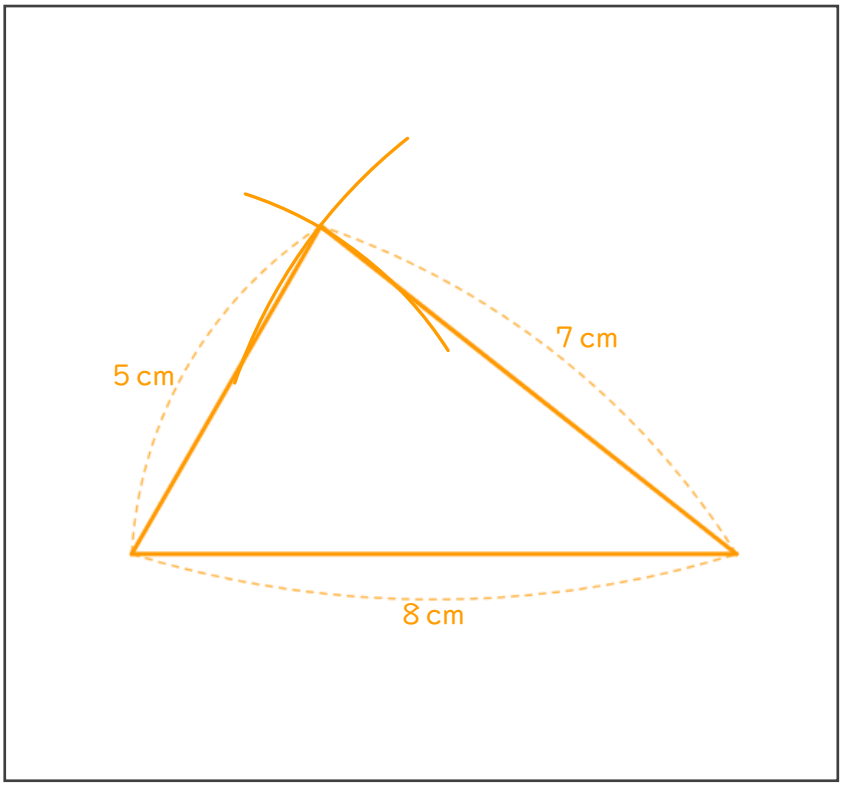

4 cm × 2 ＝ 8 cm

2.5cm × 2 ＝ 5 cm

3.5cm × 2 ＝ 7 cm

すらすらぷりんと